KENDRIYA VIDYALAYA,TPKM,MADURAI

WORKSHEET

5.Does it look the same

CLASS: V ____ **Roll No: _____**

Name:_____ **Date: _____**

Answer the following questions:

1.

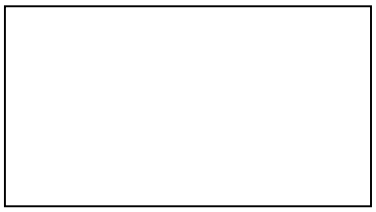

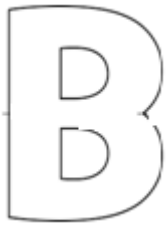

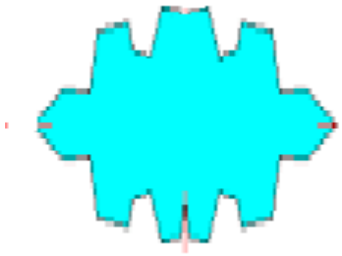

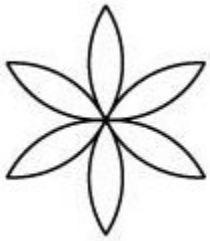

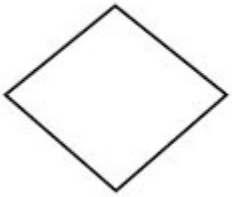

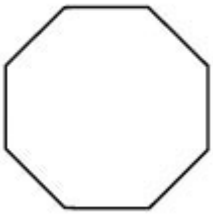

How many lines of symmetry can you draw through these figures?

2. Match them correctly.

Horizontal Symmetry

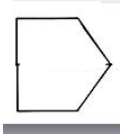

Horizontal and Vertical Symmetry

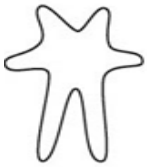

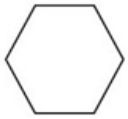

Vertical Symmetry,

3.

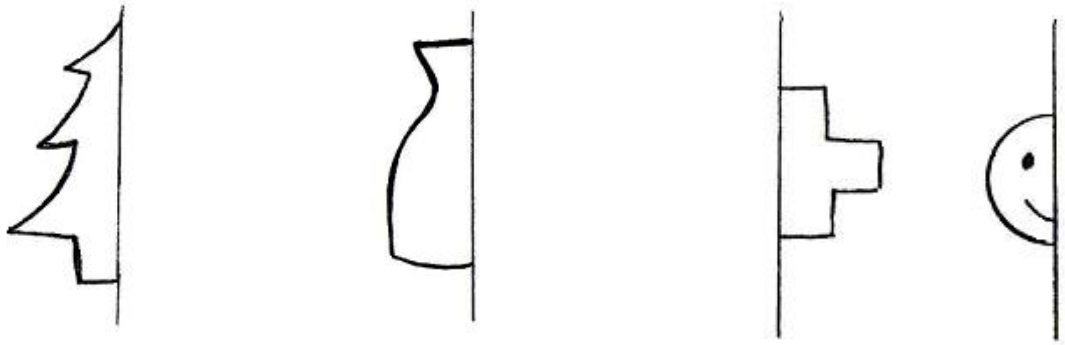

Draw the other half of the following figures to show reflection symmetry

4.

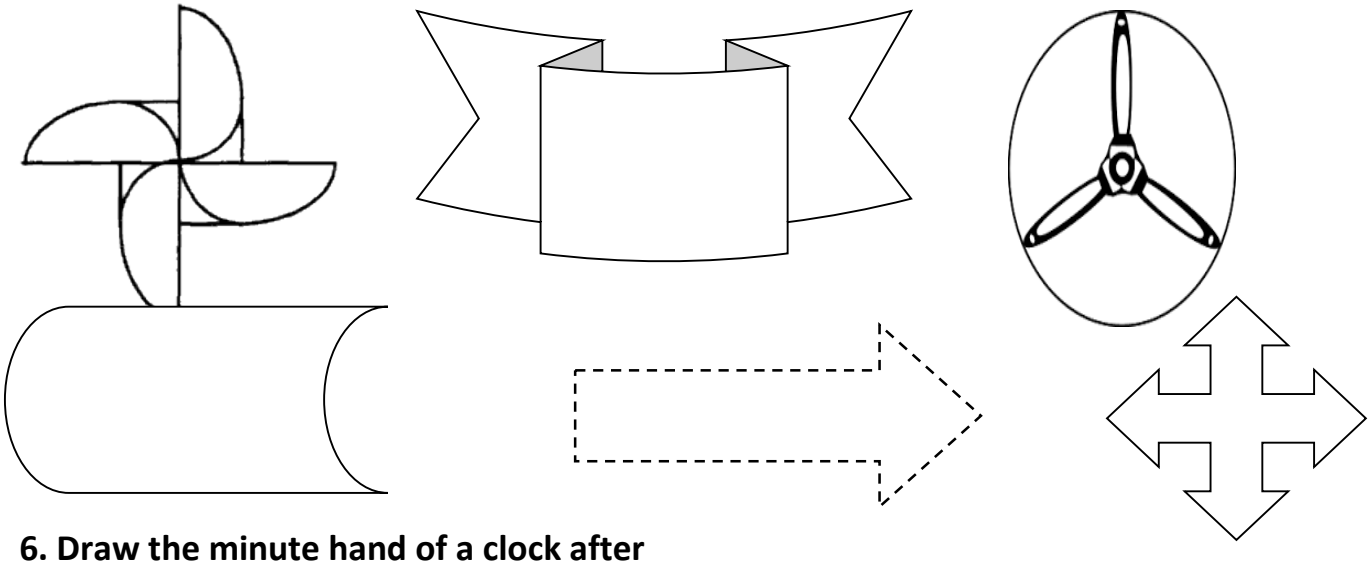

Tick the figures that to show rotational symmetry.

6. Draw the minute hand of a clock after

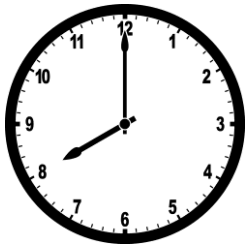

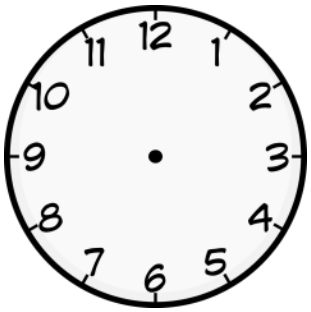

$\frac{1}{4}$ **turn**

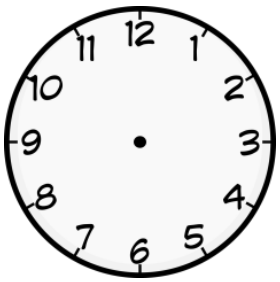

$\frac{1}{2}$ **turn**